Summer Math Packet

Kindergarten going into first

Let's Do!

1

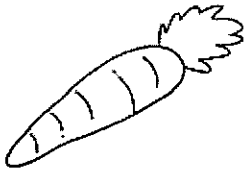

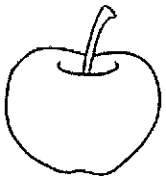

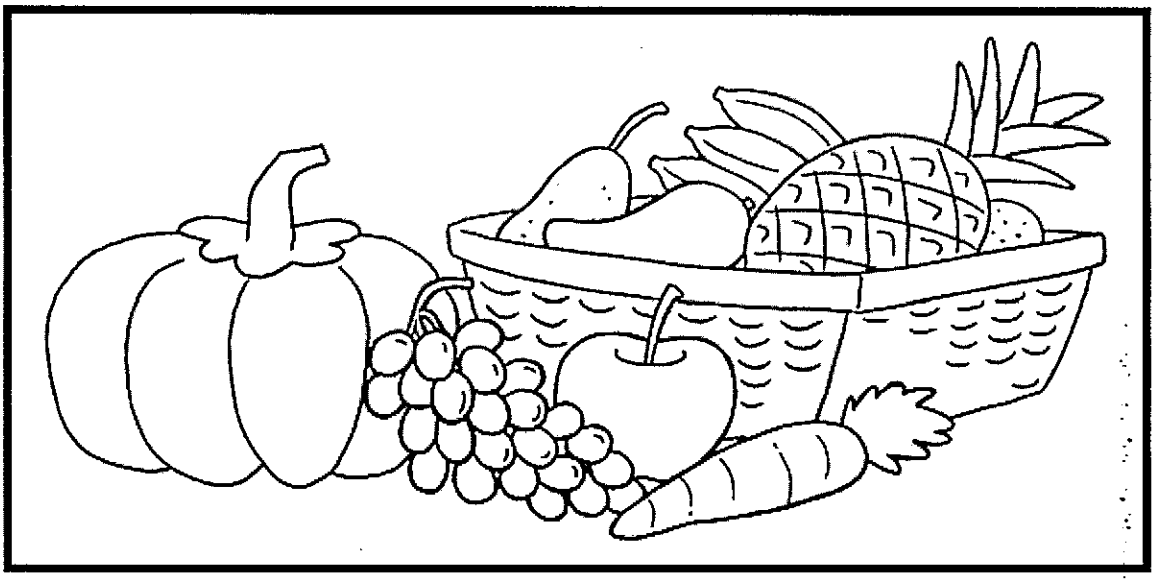

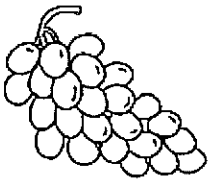

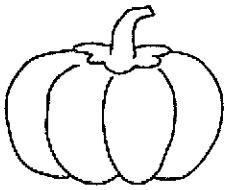

Look for the same things. Color.

© 2012 Marshall Cavendish International (Singapore) Private Limited. Copying is permitted; see page ii.

Name: _____ Date: _____

2 Draw two fruits that are the same.

© 2012 Marshall Cavendish International (Singapore) Private Limited. Copying is permitted; see page ii.

Name: _____ Date: _____

3 Draw two animals that are different.

© 2012 Marshall Cavendish International (Singapore) Private Limited. Copying is permitted; see page ii.

Name: _____ Date: _____

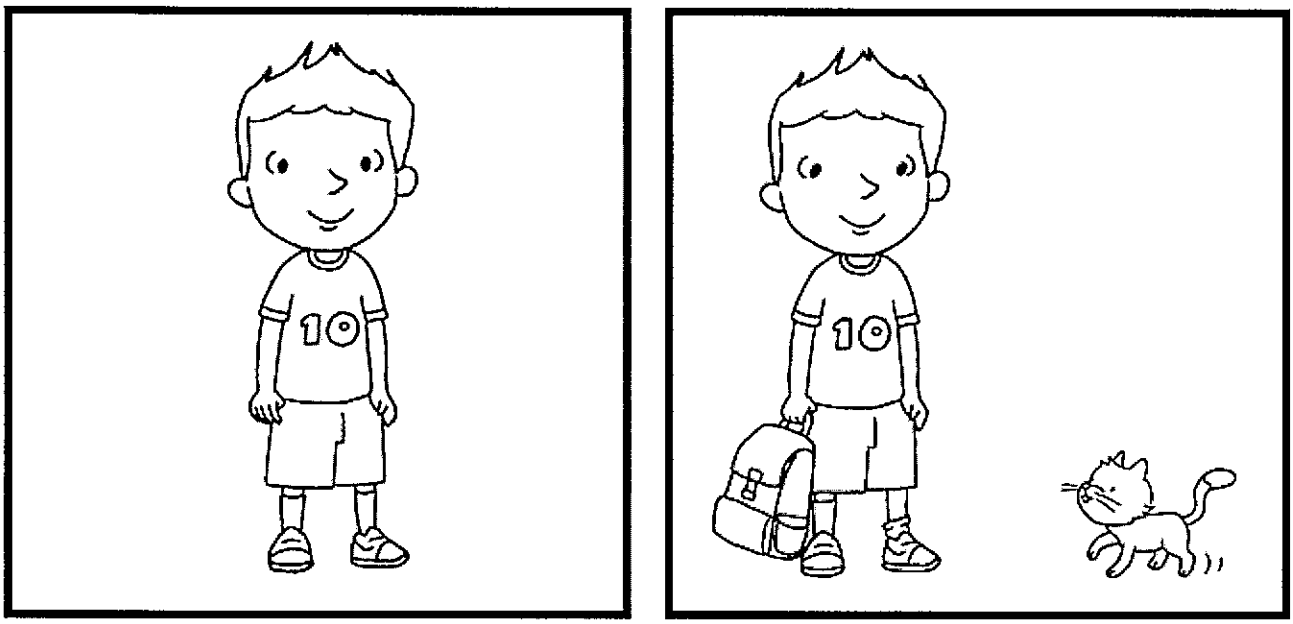

4 What is different? Circle.

5 _____ things are different.

6 Draw 5 balls.

© 2012 Marshall Cavendish International (Singapore) Private Limited. Copying is permitted; see page ii.

Name: _____ Date: _____

7 Pair.

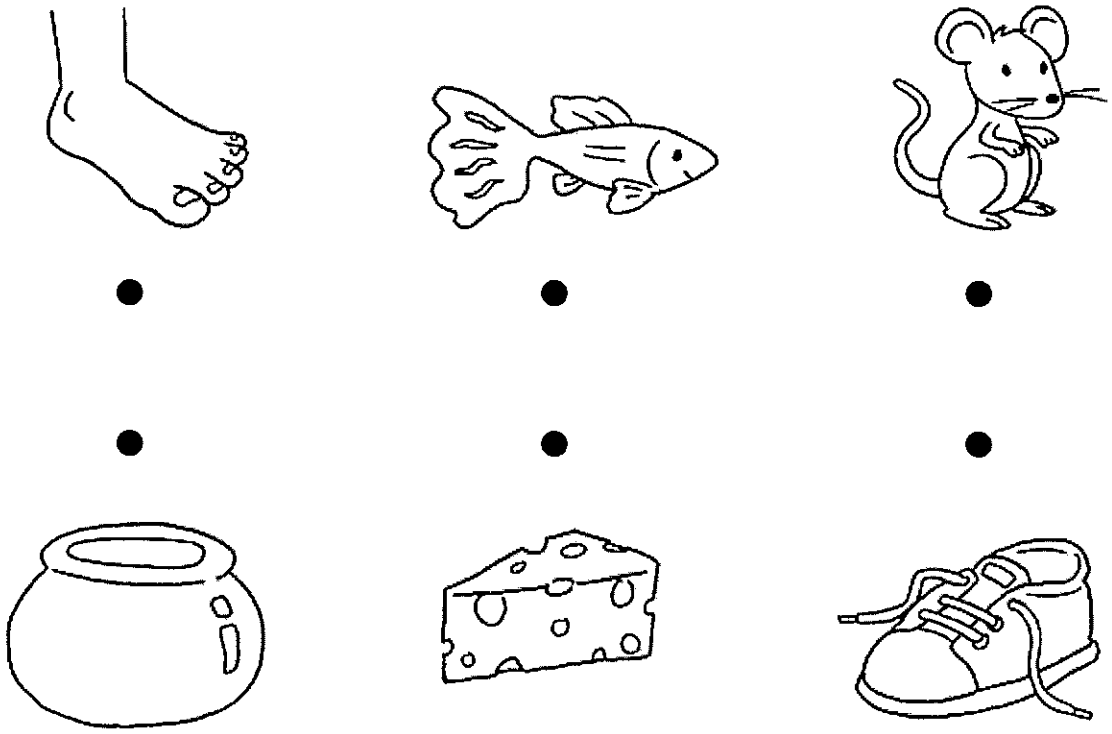

8 Circle the groups of 3.

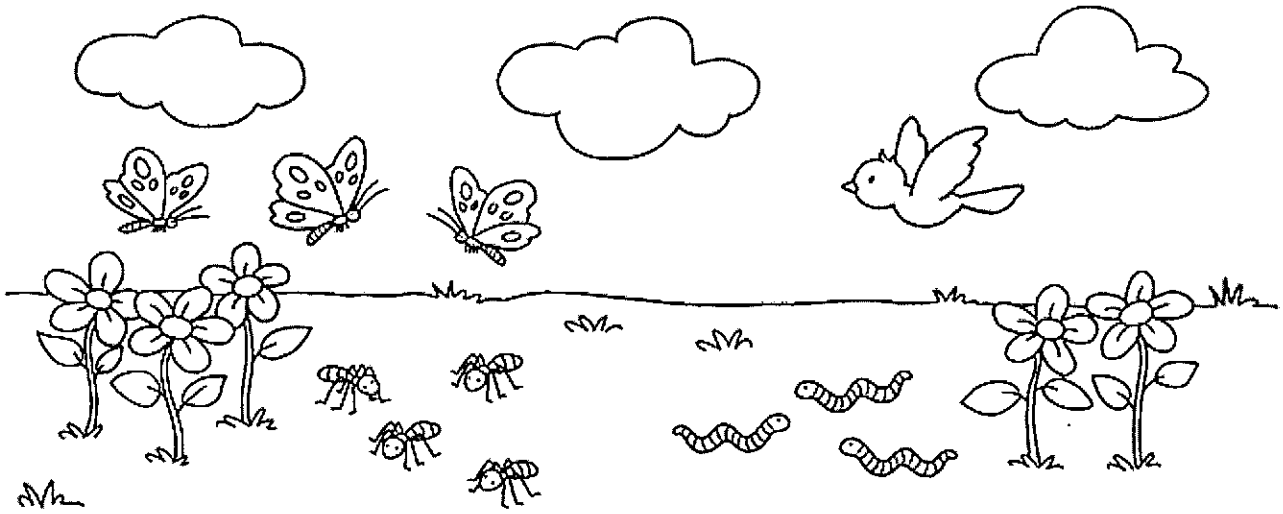

© 2012 Marshall Cavendish International (Singapore) Private Limited. Copying is permitted, see page ii.

Name: _____ Date: _____

9 What is missing? Complete the set.

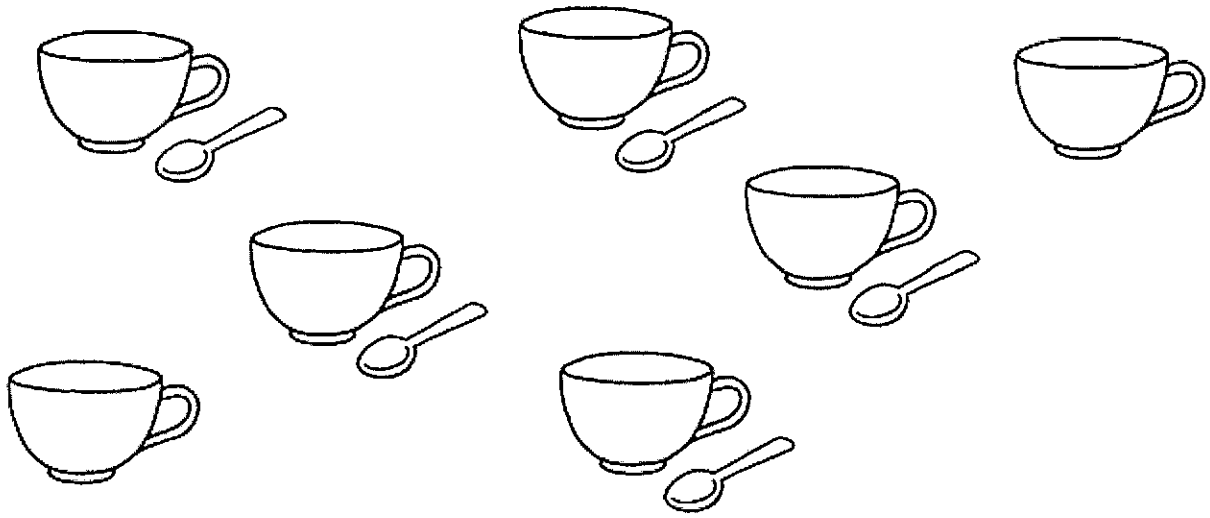

10 Write the missing numbers.

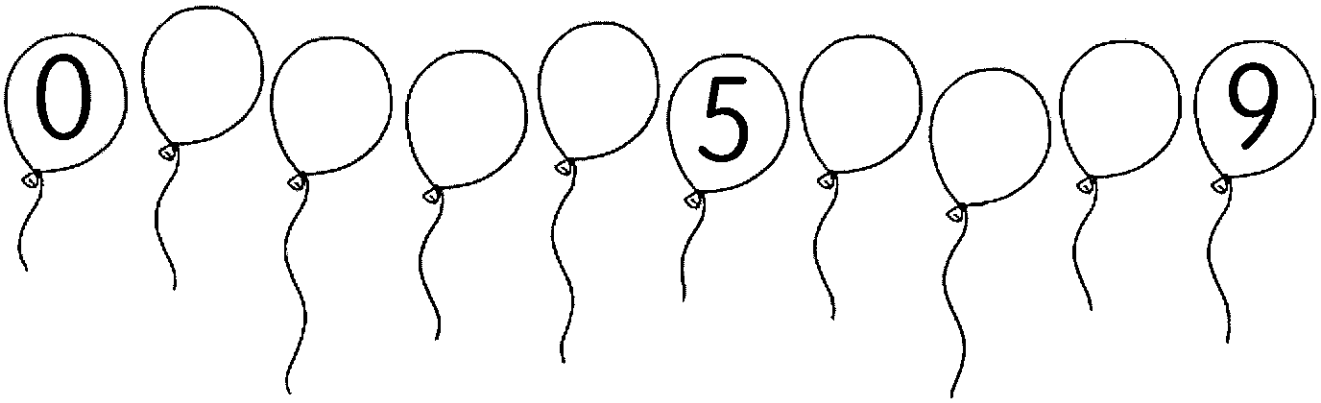

© 2012 Marshall Cavendish International (Singapore) Private Limited. Copying is permitted; see page ii.

Let's Do!

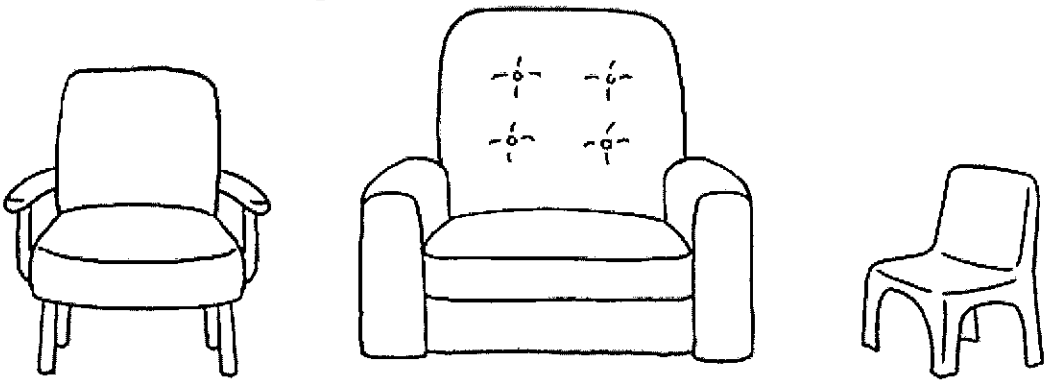

1 Circle the small chair.
Color the big chair.

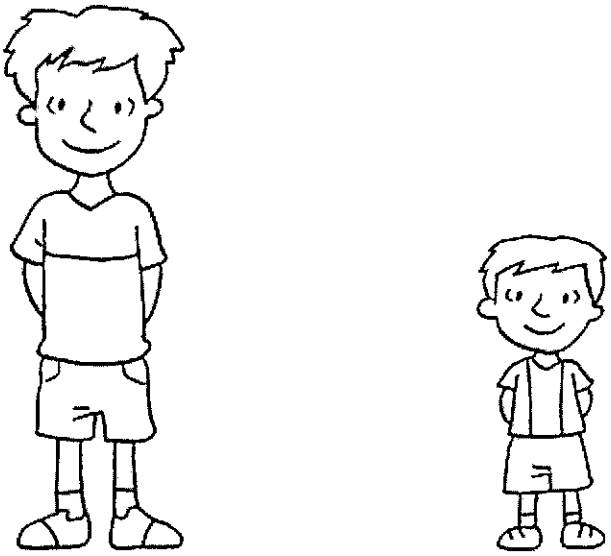

2 Circle the taller boy.
Color the shorter boy.

© 2012 Marshall Cavendish International (Singapore) Private Limited. Copying is permitted; see page ii.

Name: _____ Date: _____

3 Circle the heaviest fruit.

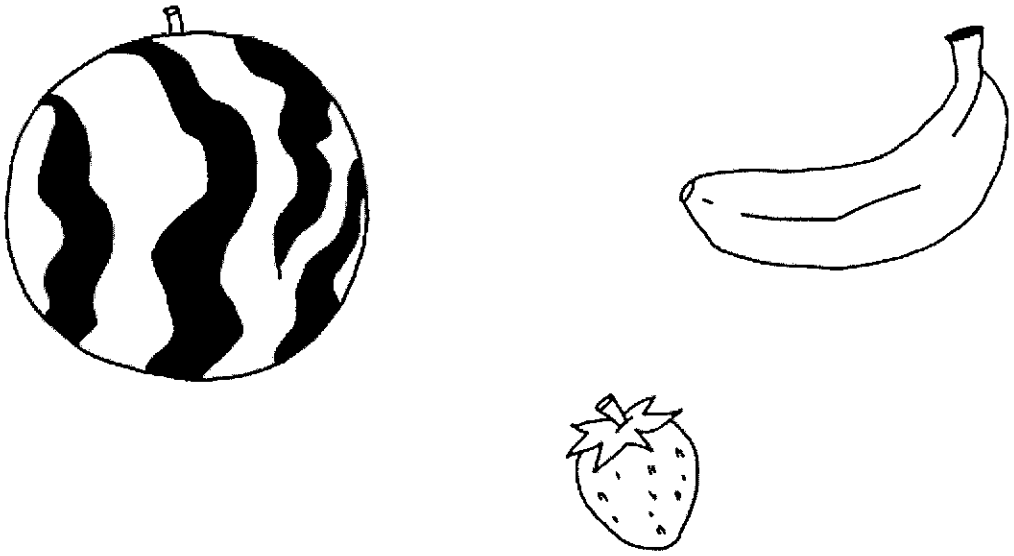

4

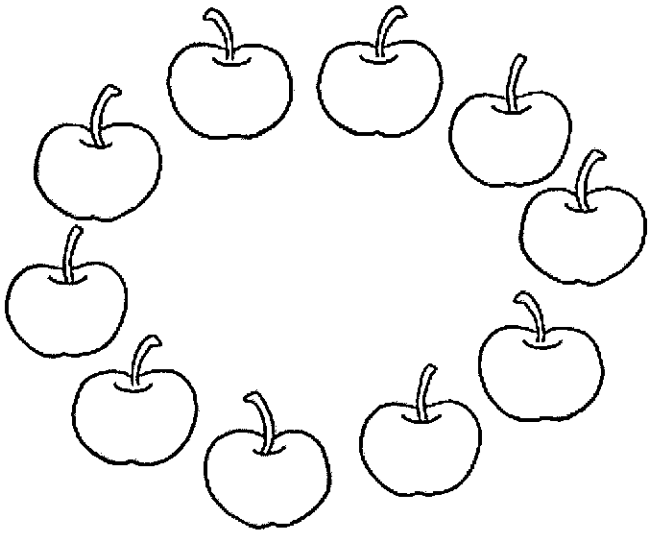

There are _____ apples.

© 2012 Marshall Cavendish International (Singapore) Private Limited. Copying is permitted; see page ii.

Name: _____ Date: _____

5

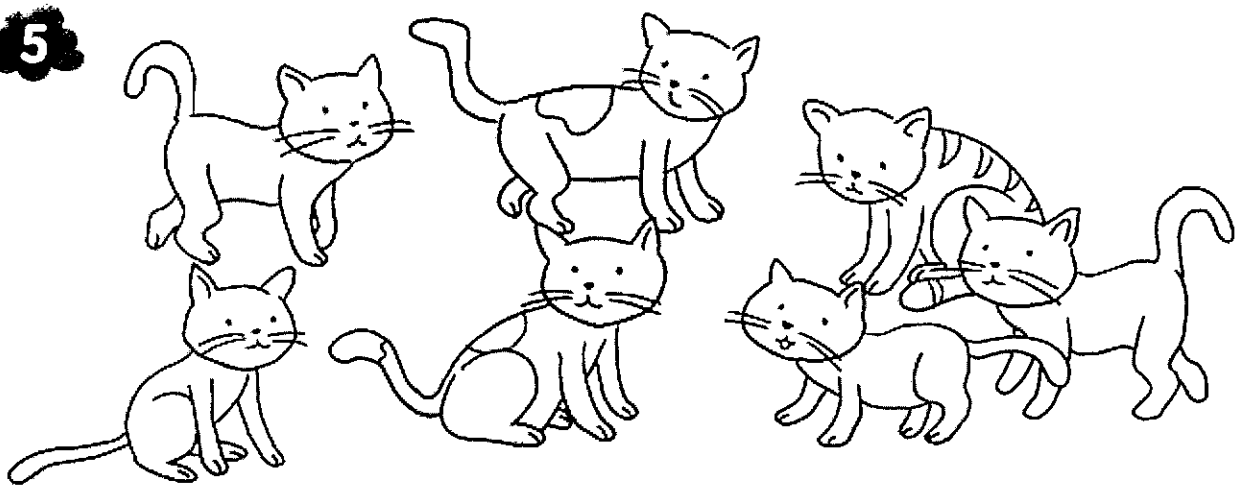

There are _____ cats.

6

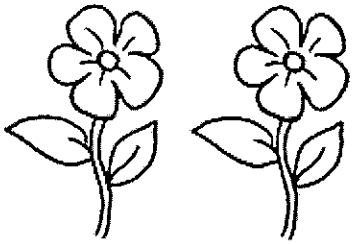

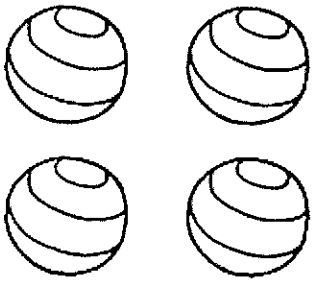

Draw one more.
How many in all?

© 2012 Marshall Cavendish International (Singapore) Private Limited. Copying is permitted; see page ii.

Name: _____ Date: _____

7 Which group has fewer than 4? Circle.

a.

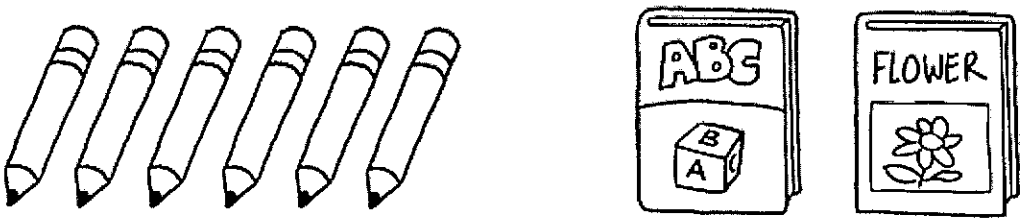

b.

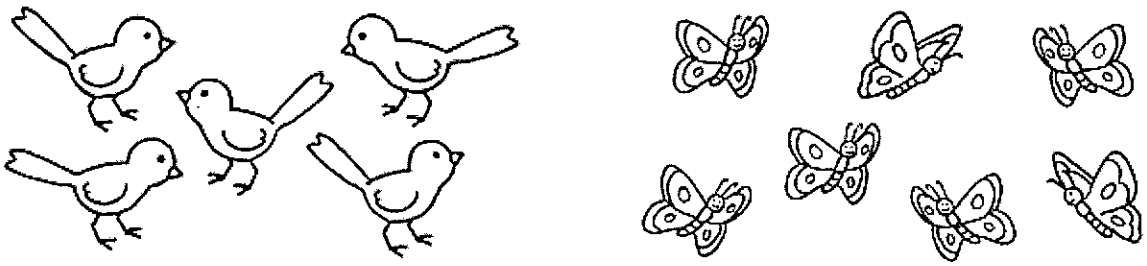

Which group has fewer than 6? Circle.

---

8 Draw a big ball.
Draw a small ball.

Big ball

Small ball

© 2012 Marshall Cavendish International (Singapore) Private Limited. Copying is permitted; see page ii.

Name: _____ Date: _____

9

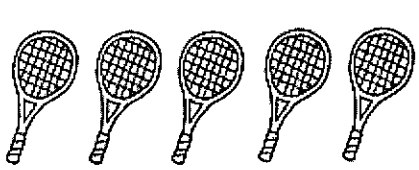

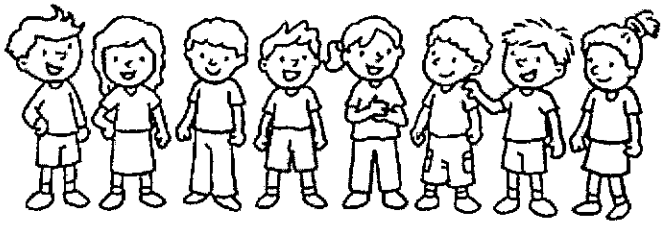

Each 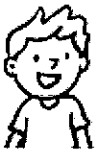 needs a 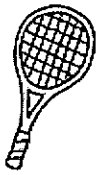 .

How many more 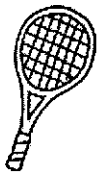 do we need? _____

10

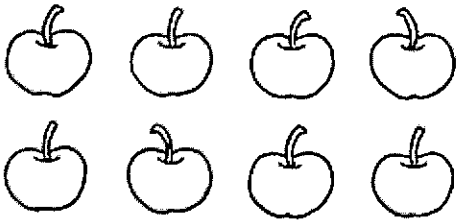

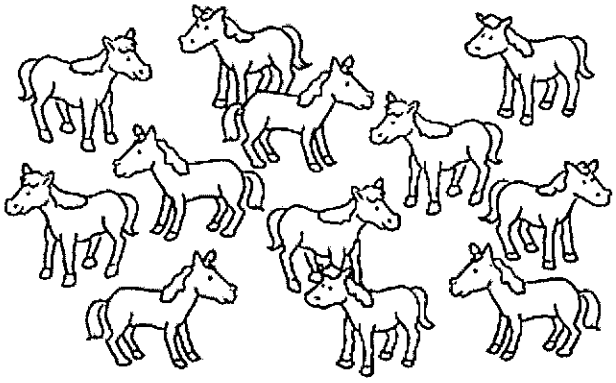

Each 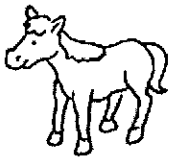 wants an 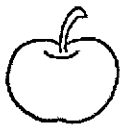 .

How many more 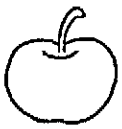 do we need? _____

© 2012 Marshall Cavendish International (Singapore) Private Limited. Copying is permitted; see page ii.

Let's Do!

1 What comes next? Color the shape.

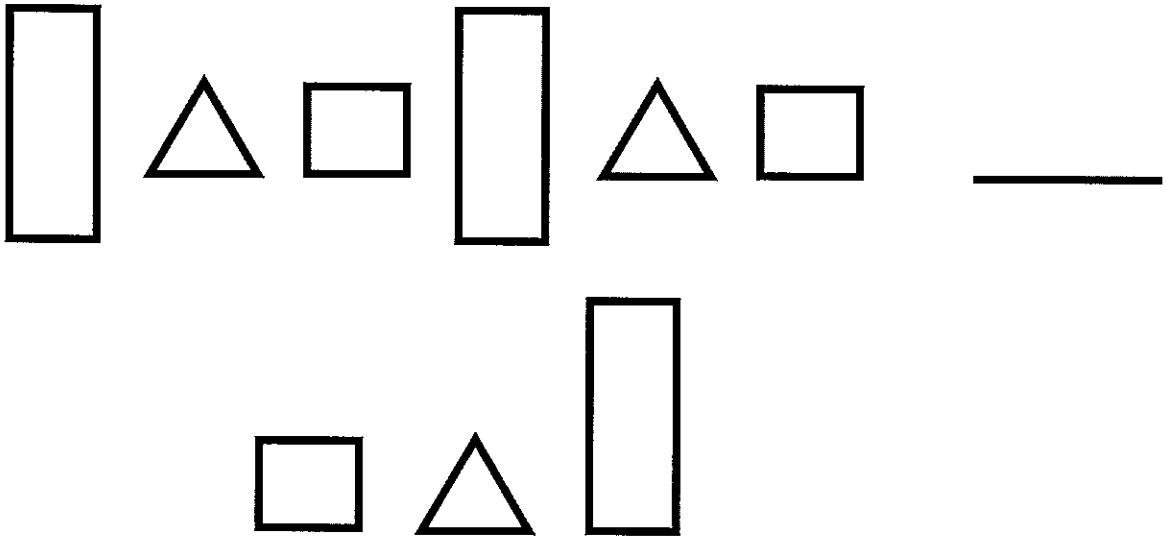

2 What comes next? Draw the shape.

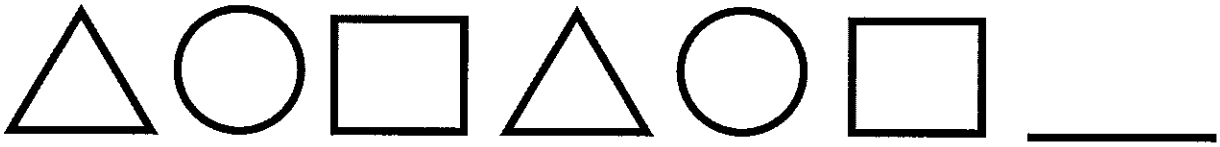

© 2012 Marshall Cavendish International (Singapore) Private Limited. Copying is permitted; see page ii.

Name: _____ Date: _____

3 Which shows a greater number? Circle.

a.

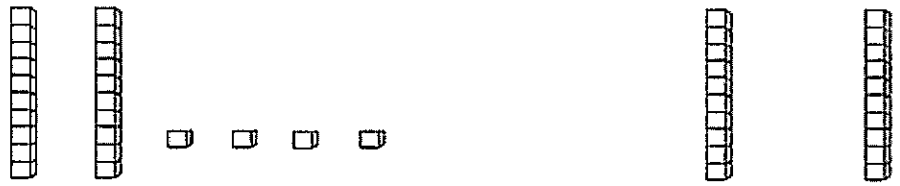

b.

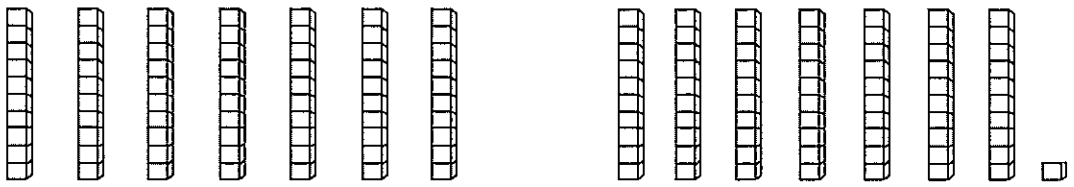

4 How many? Circle.

a.

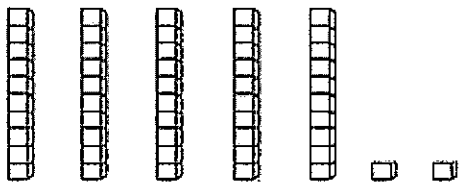

25 **52** **62**

b.

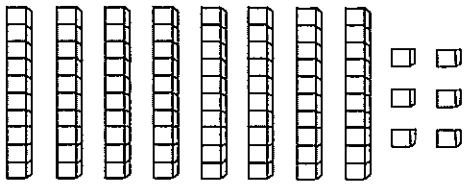

68 **76** **86**

© 2012 Marshall Cavendish International (Singapore) Private Limited. Copying is permitted; see page ii.

Name: _____ Date: _____

5

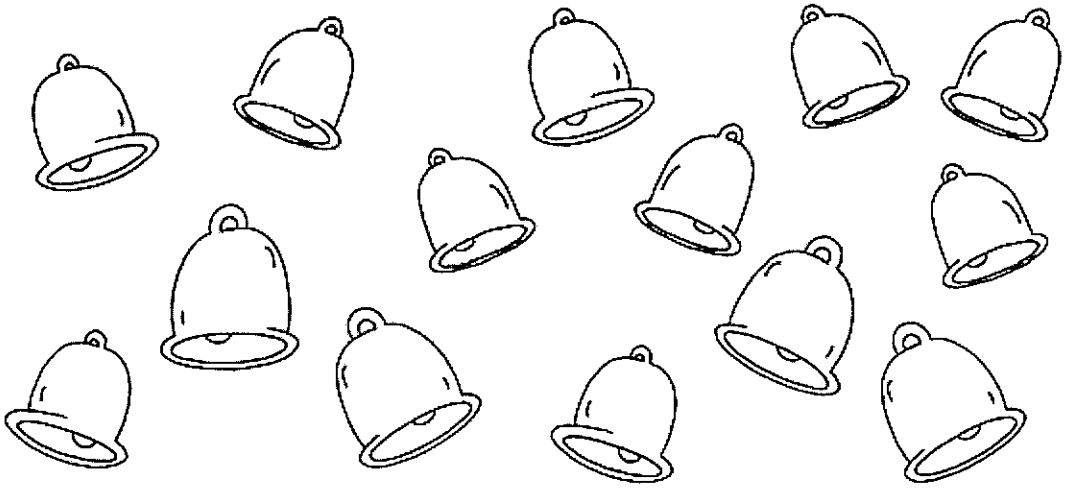

Count by 2s.

How many in all? _____

6

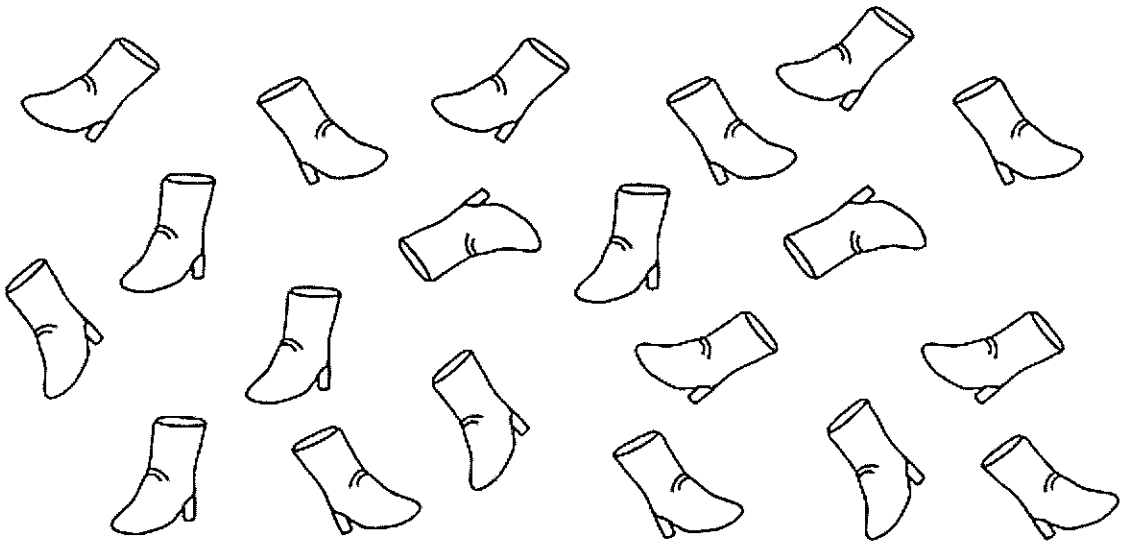

Count by 5s.

How many in all? _____

© 2012 Marshall Cavendish International (Singapore) Private Limited. Copying is permitted; see page ii.

Name: _____ Date: _____

7

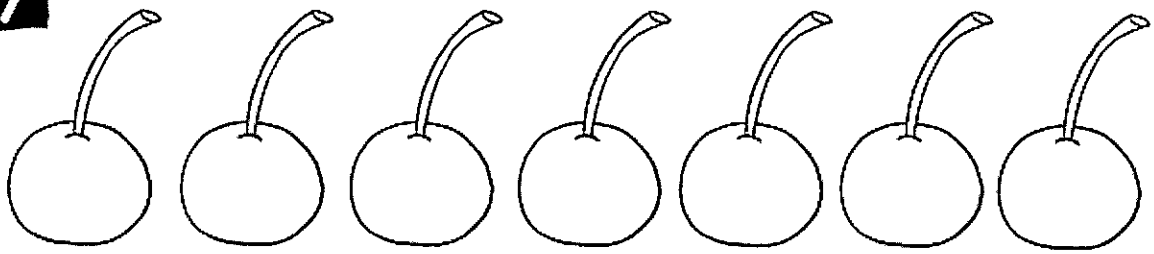

0	1	2	3	4	5	6	7	8	9	10

Use the number train. Add on 2 more cherries.

Then, there are _____ cherries in all.

8

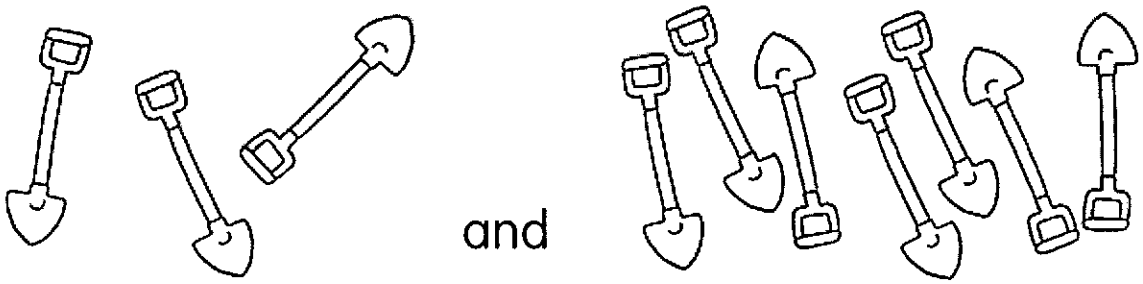

How many in all? Count and circle.

0	1	2	3	4	5	6	7	8	9	10

© 2012 Marshall Cavendish International (Singapore) Private Limited. Copying is permitted; see page ii.

Name: _____ Date: _____

9 Count and write.

2 and 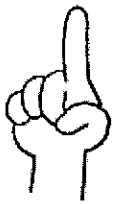 is _____.

7 and 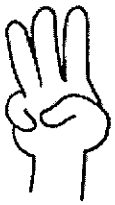 is _____.

---

10 What are your favorite fruits? Draw. Compare with a friend.

1st choice

2nd choice

3rd choice

© 2012 Marshall Cavendish International (Singapore) Private Limited. Copying is permitted; see page ii.

Let's Do!

1

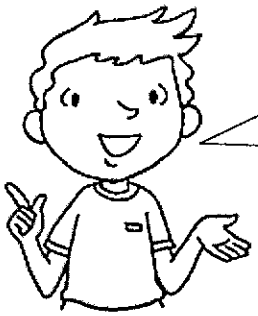

Circle.

What day comes after Tuesday?

Monday Wednesday Thursday

2

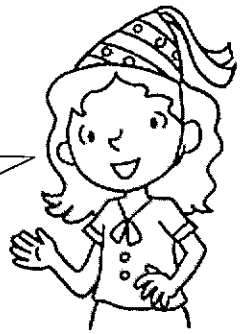

Circle.

My birthday is in the month between August and October. Which month is my birthday in?

July November September

© 2012 Marshall Cavendish International (Singapore) Private Limited. Copying is permitted; see page ii.

Name: _____ Date: _____

3 How many more to make 10?
Count and write.

a.

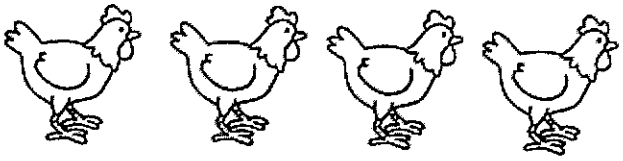

_____

b.

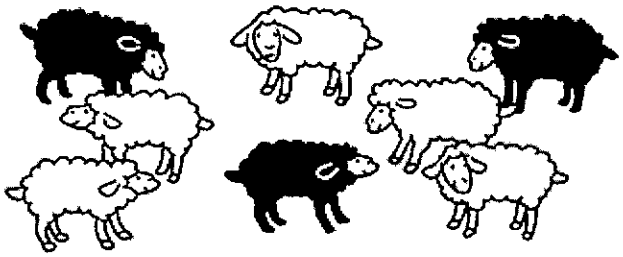

_____

---

4 How many more to make 10? Write.

a.

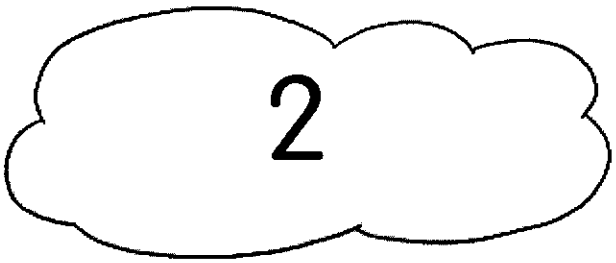

_____

b.

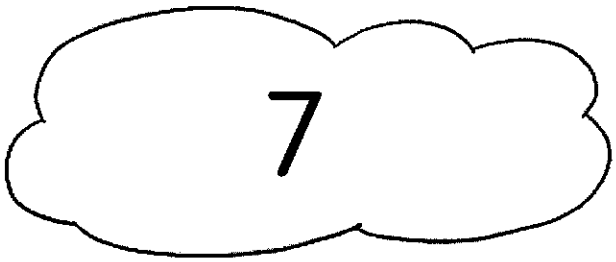

_____

© 2012 Marshall Cavendish International (Singapore) Private Limited. Copying is permitted; see page ii.

Name: _____ Date: _____

5

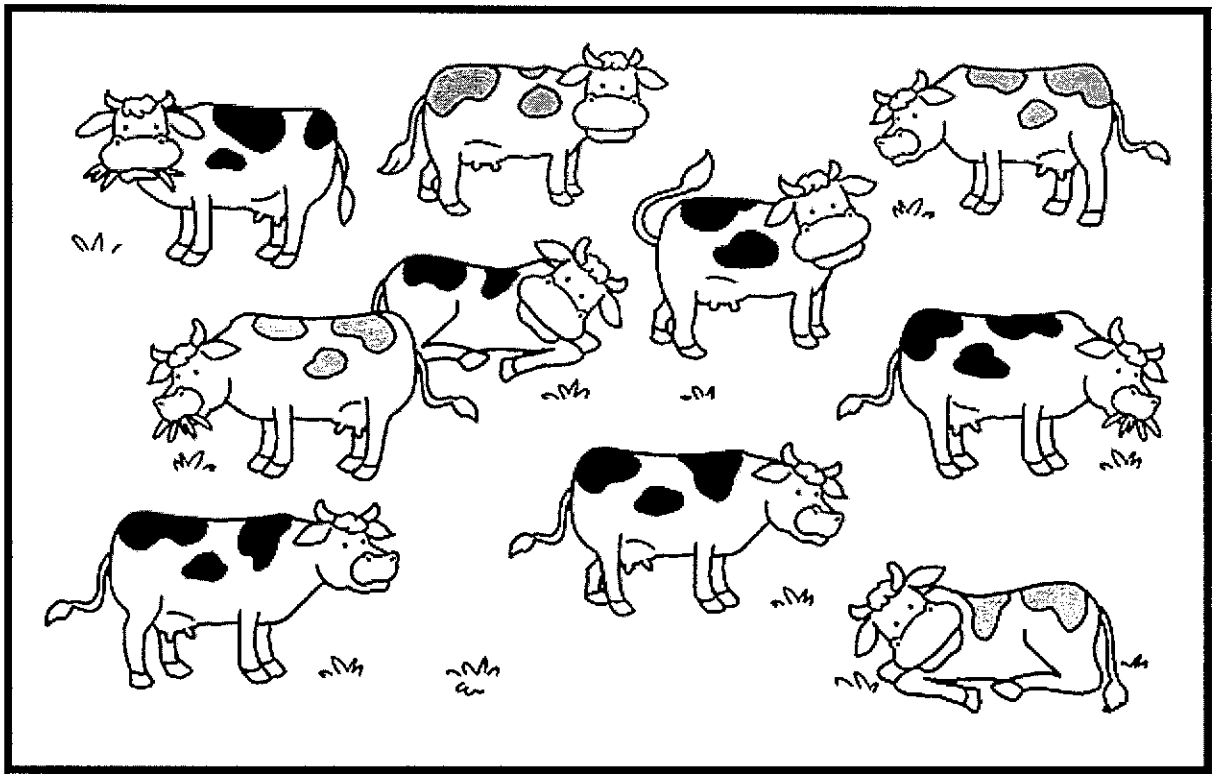

a. How many 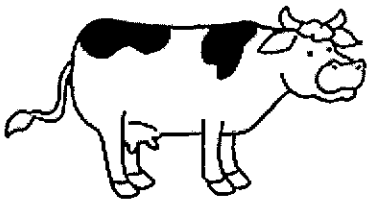 ? _____

b. How many 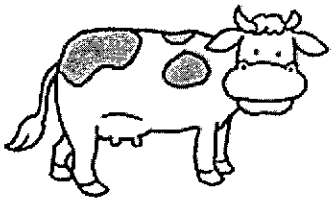 ? _____

c. How many cows in all? _____

© 2012 Marshall Cavendish International (Singapore) Private Limited. Copying is permitted; see page ii.

Name: _____ Date: _____

6

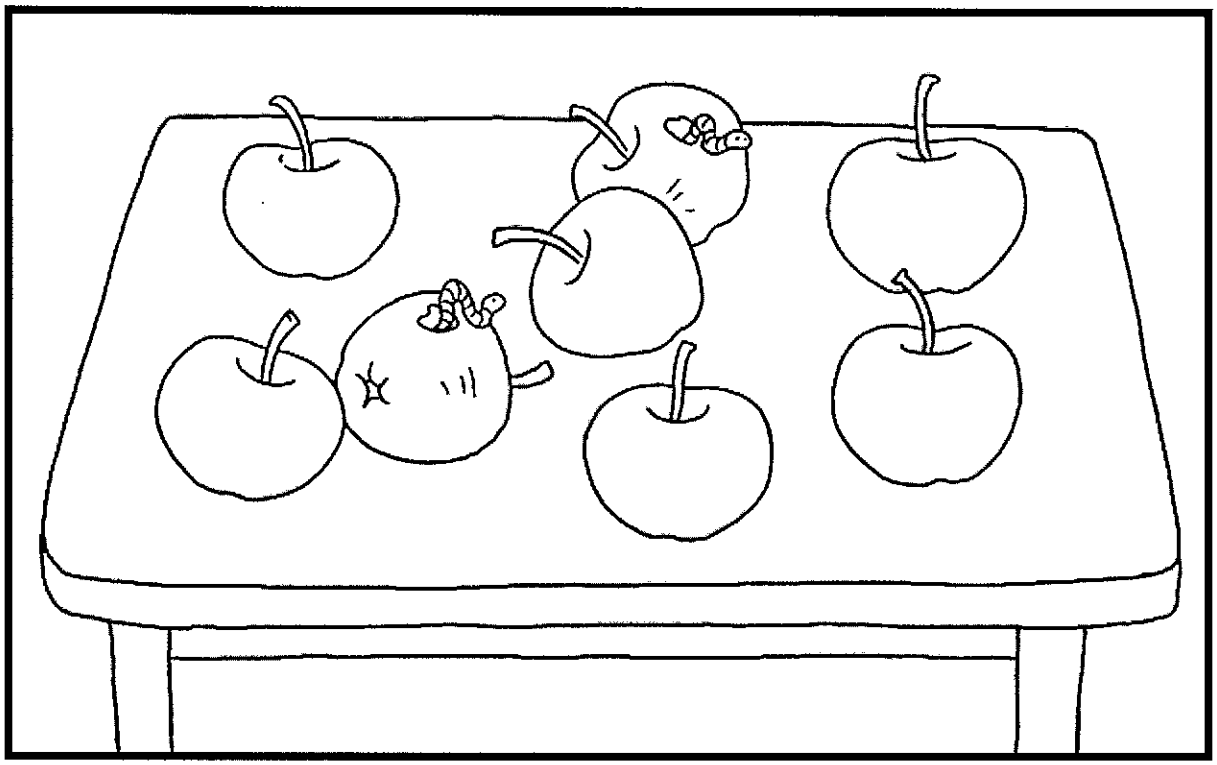

a. How many 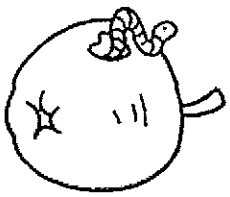 ? _____

b. How many 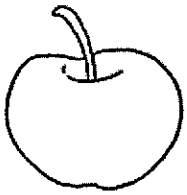 ? _____

c. How many apples in all? _____

d. How many more to make 10? _____

© 2012 Marshall Cavendish International (Singapore) Private Limited. Copying is permitted; see page ii.

Name: _____ Date: _____

7 How many? Count and circle.

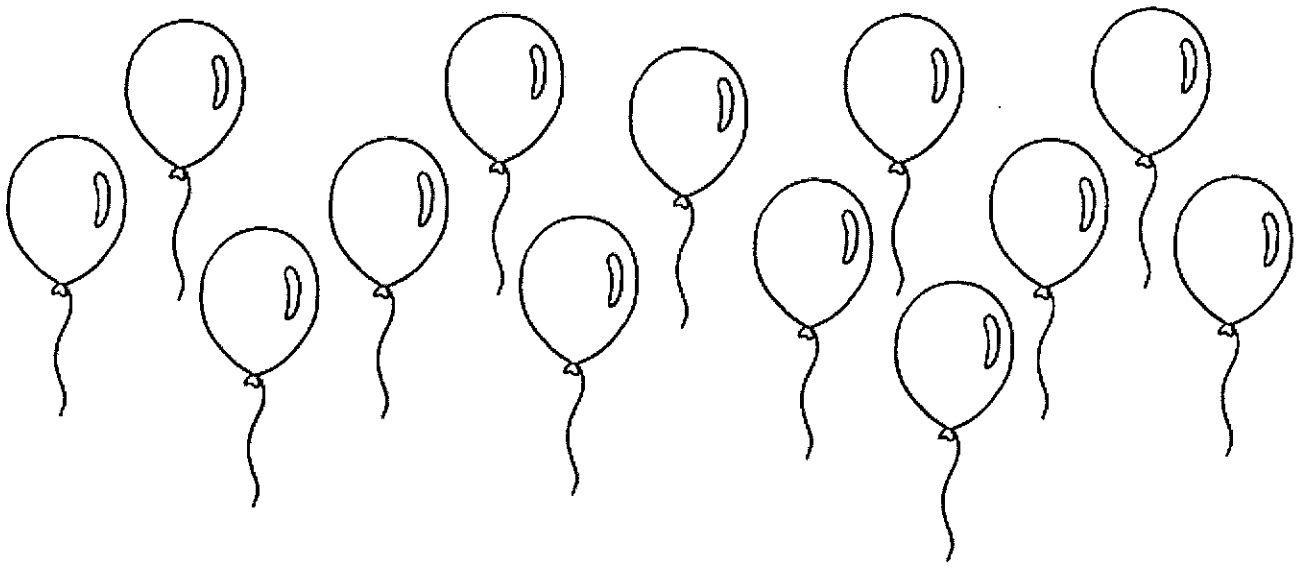

12 13 14

---

8 How many? Count and write.

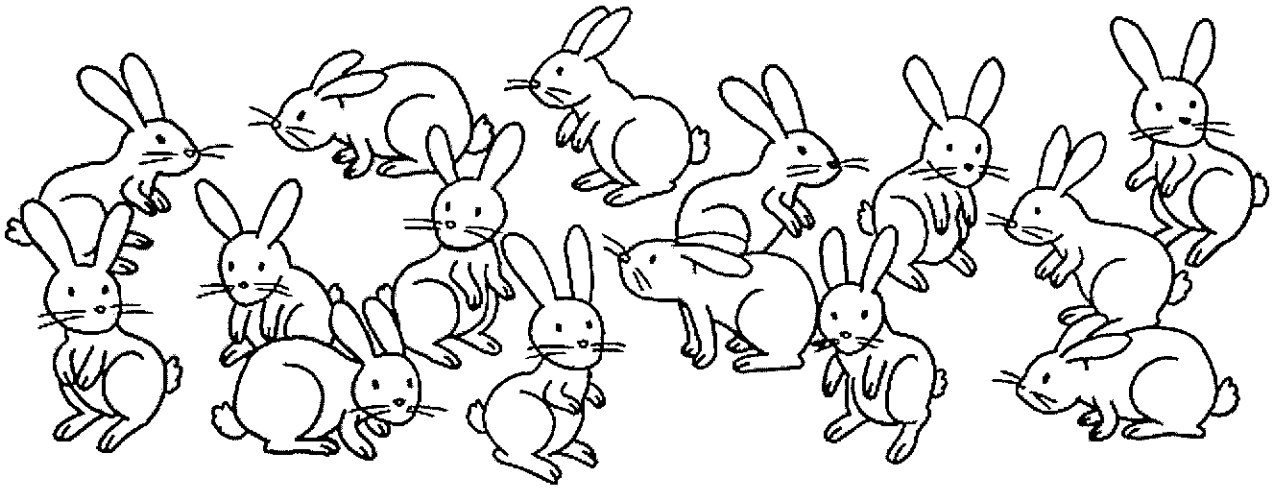

There are _____ rabbits in all.

© 2012 Marshall Cavendish International (Singapore) Private Limited. Copying is permitted; see page ii.

Name: _____ Date: _____

9 How many? Count and write.

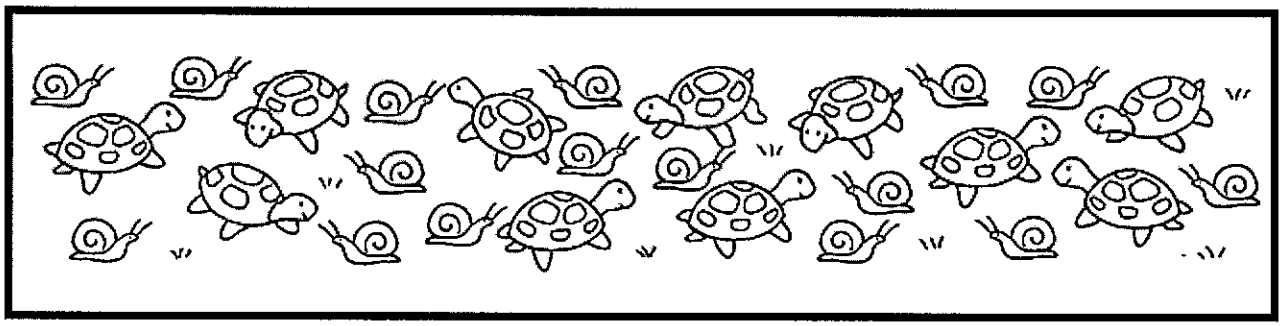

a. There are _____ 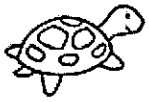 .

b. There are _____ 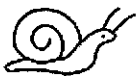 .

10

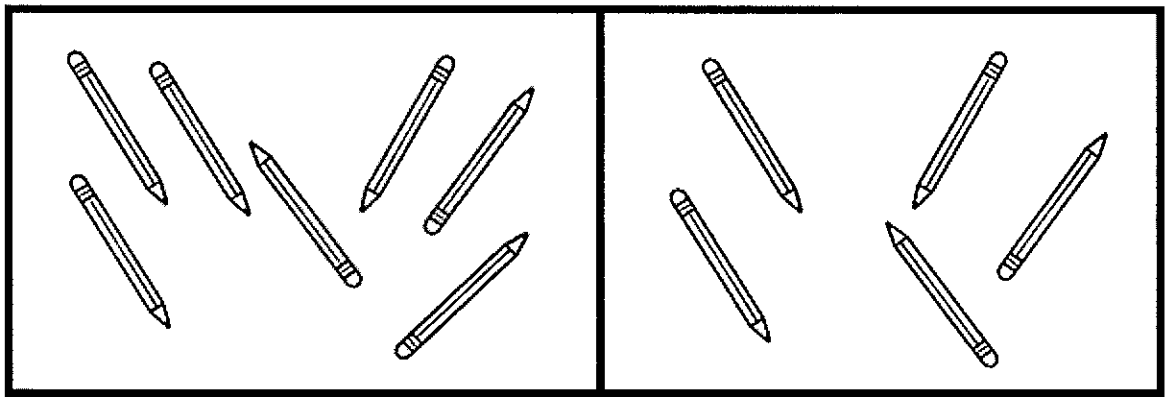

a. Count how many. _____

b. How many more to make 15? _____

© 2012 Marshall Cavendish International (Singapore) Private Limited. Copying is permitted; see page ii.

Let's Do!

1 Draw a long .

Draw a short .

Long

Short

2

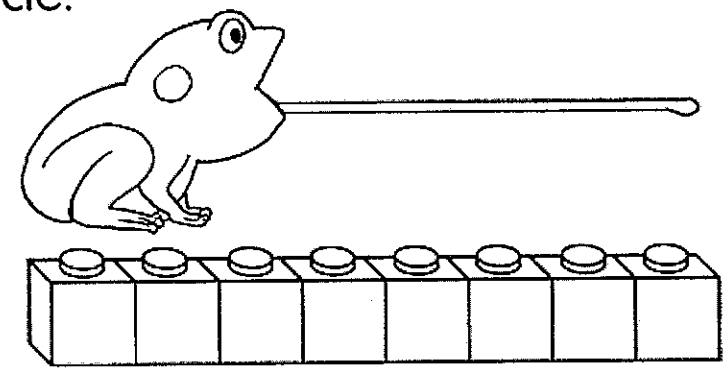

Circle.

The frog's tongue is about _____ long.

© 2012 Marshall Cavendish International (Singapore) Private Limited. Copying is permitted; see page ii.

Name: _____ Date: _____

3 Color the item that does not belong.

a.

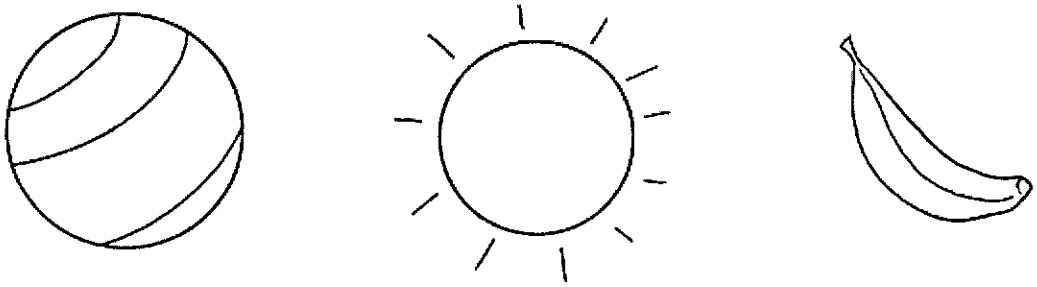

b.

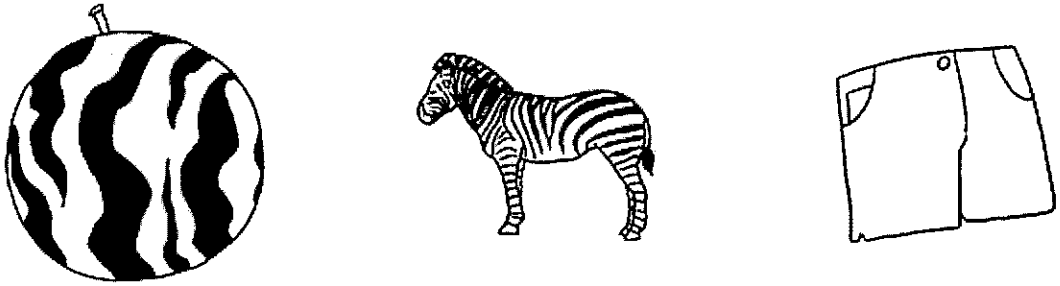

---

4 Count and write.

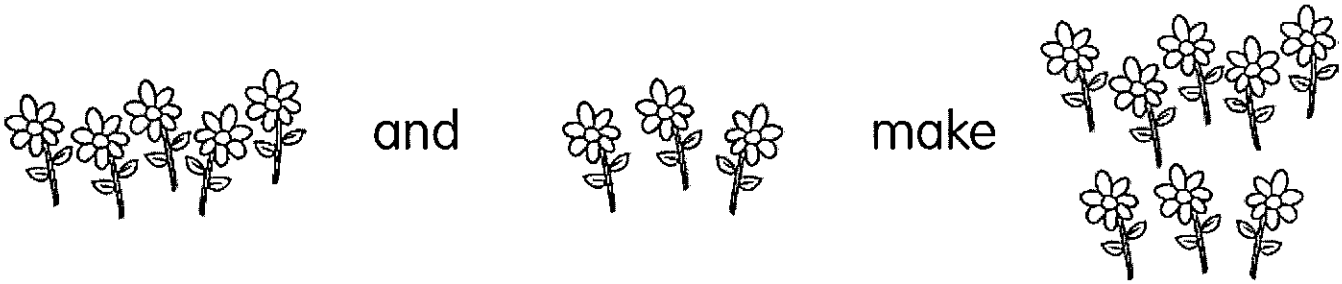

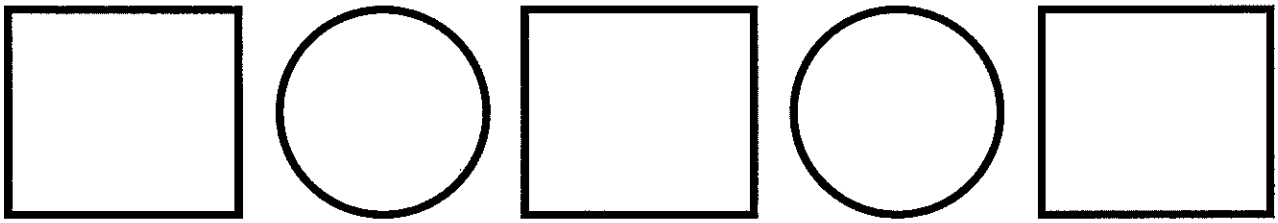

© 2012 Marshall Cavendish International (Singapore) Private Limited. Copying is permitted; see page ii.

Name: _____ Date: _____

5

a.

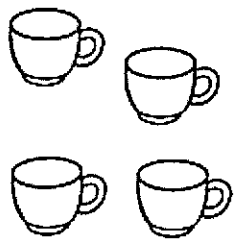

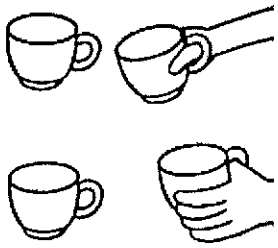

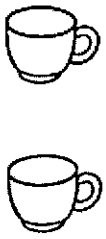

There are
4 cups.

Take away
2 cups.

How many
are left?

b.

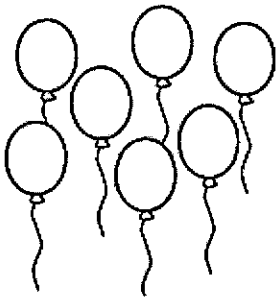

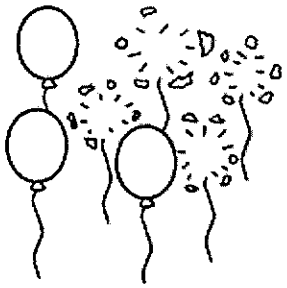

There are
7b alloons.

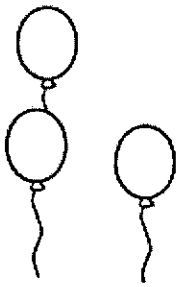

4 balloons
burst.

How many
are left?

© 2012 Marshall Cavendish International (Singapore) Private Limited. Copying is permitted; see page ii.

Name: _____ Date: _____

6

a.

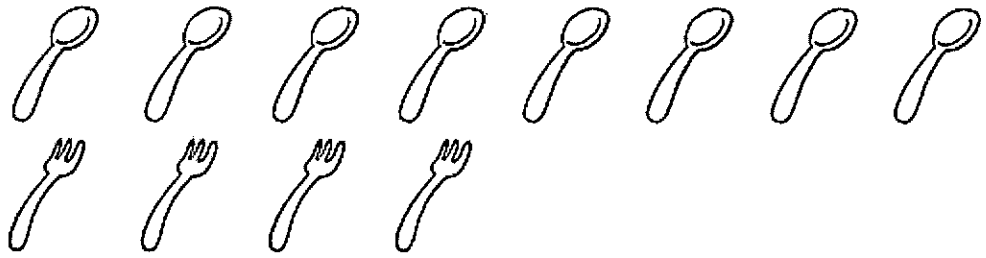

How many more 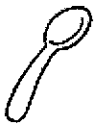 ? _____

☐ − ☐ = ☐

b.

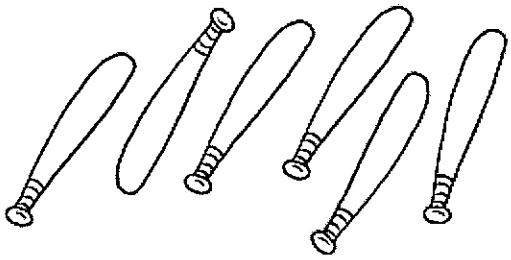

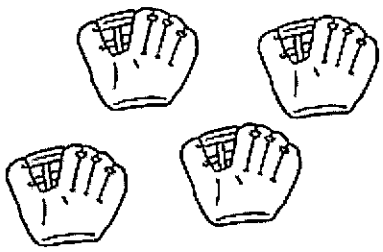

☐ − ☐ = ☐

There are _____ more 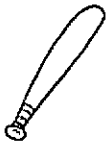 .

© 2012 Marshall Cavendish International (Singapore) Private Limited. Copying is permitted; see page ii.

Name: _____ Date: _____

7

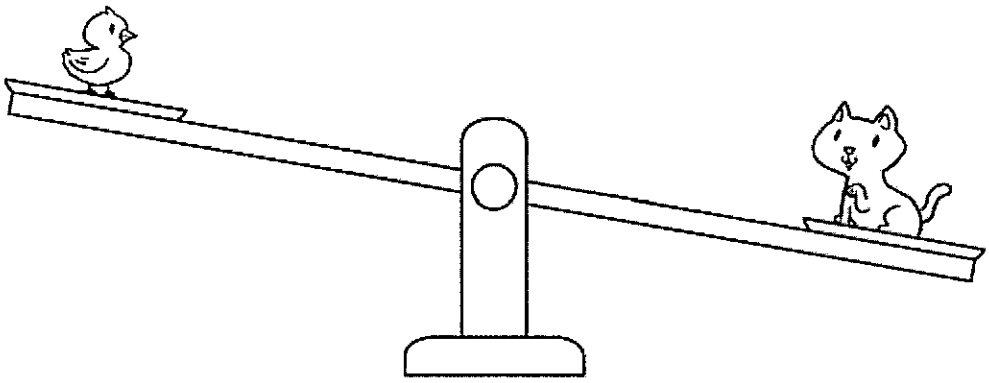

Circle the heavier animal.
Color the lighter animal.

8

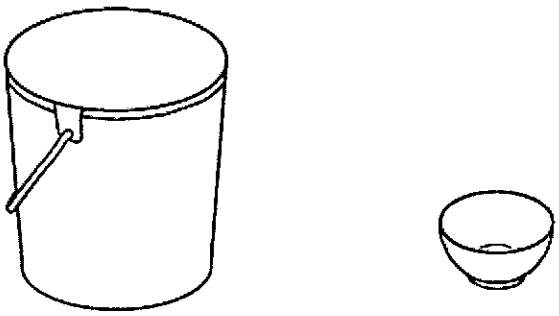

Circle the container that holds more.
Color the container that holds less.

© 2012 Marshall Cavendish International (Singapore) Private Limited. Copying is permitted; see page ii.